Digital Time - Half Past

What is the time?

Write digits in the clocks to show the time. The first one has been done for you.

2 : 30

half past 2

:

half past 5

:

half past 10

:

half past 8

:

half past 12

:

half past 3

:

half past 9

:

half past 7

:

half past 1

:

half past 4

:

half past 11

:

half past 6

REGENT STUDIES
Focused education on life's walk!
www.regentstudies.com

Digital Time - Half Past **Answer sheet**

What is the time?

Write digits in the clocks to show the time. The first one has been done for you.

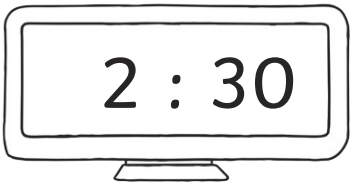

half past 2

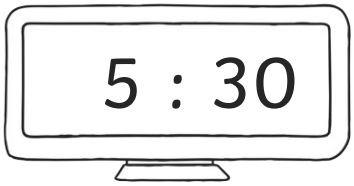

half past 5

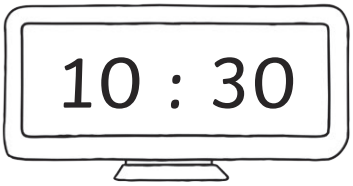

half past 10

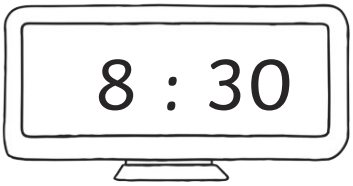

half past 8

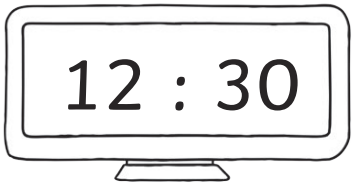

half past 12

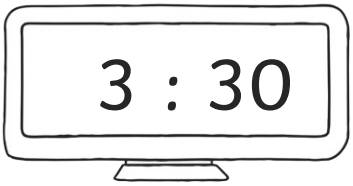

half past 3

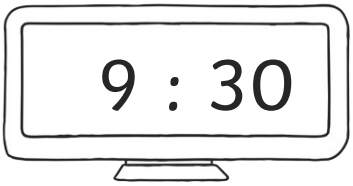

half past 9

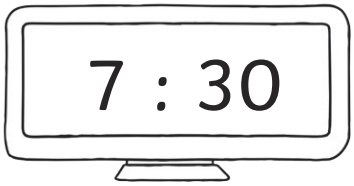

half past 7

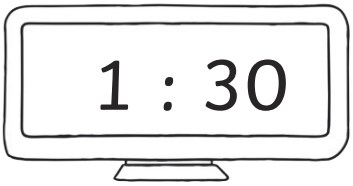

half past 1

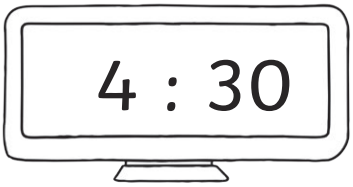

half past 4

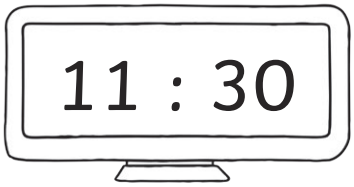

half past 11

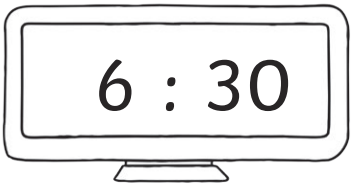

half past 6